Time Task Cards

1

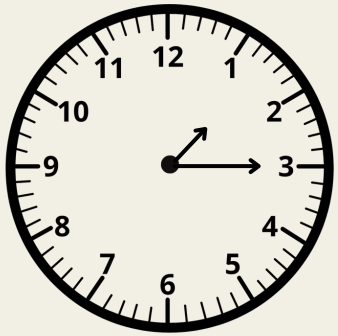

Which is closest to the time shown on this clock?

2

Which clock below shows the time 8:35?

A.

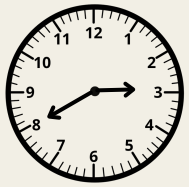

C.

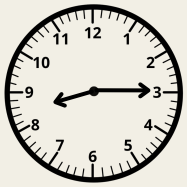

B.

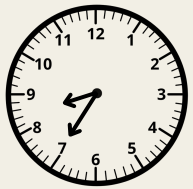

D.

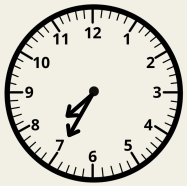

3

How many minutes are in 4 hours?

4

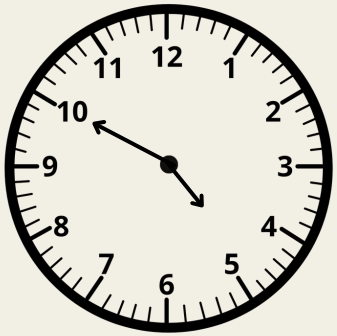

Which is closest to the time shown on this clock?

A. 4:50

B. 5:50

C. 10:25

D. 5:10

5

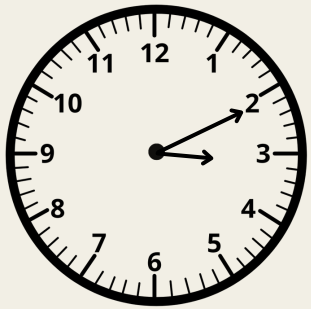

Chase began his homework at the time shown on the clock below.

He finished his homework 2 hours later. At what time did Chase finish his homework?

6 Anna went to work for 5 hours. How many minutes are equivalent to 5 hours?

A. 300

B. 500

C. 5

D. 30

7 When Mario got home from school, he watched TV for 45 minutes. Mario started watching TV at 3:30. What time did he finish watching TV?

A. 4:45 B. 3:45 C. 2:45 D. 4:15

8

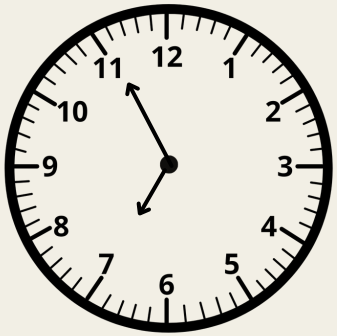

Which is closest to the time shown on this clock?

9 The school day is 7 hours and 30 minutes long, if school starts at 7:25am, what time does school end?

A. 7:55am

B. 7:55pm

C. 2:55pm

D. 2:30pm

10

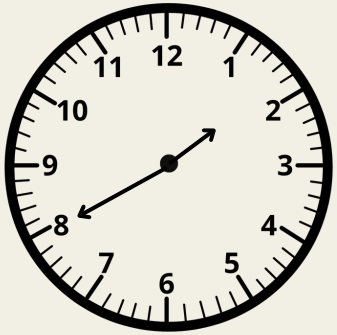

Which is closest to the time shown on this clock?

A. 2:40

B. 8:10

C. 8:05

D. 1:40

11 Skye went to her friend's house at 4:45. She left at 6:10. How long was Skye at her friend's house?

A. 1 hour 25 minutes

B. 2 hours

C. 1 hour 30 minutes

D. 1 hour 15 minutes

12

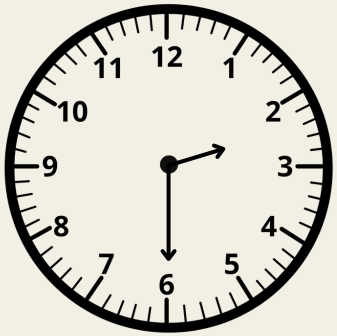

Which is closest to the time shown on this clock?

A. 6:10

B. 3:30

C. 2:30

D. 6:20

13

Joe did yard work for 3 hours. How many minutes are equivalent to 3 hours?

A. 180

B. 300

C. 90

D. 18

14

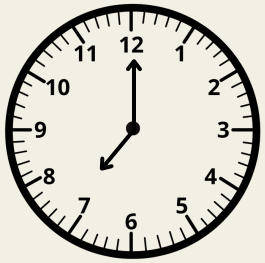

Ms. Smith's class began Math at the time shown on the clock below.

The class finished Math 1 hour and 25 minutes later. What time did they finish Math?

15

Jane went to Chick-fil-A for dinner at 6:00PM. She left Chick-fil-A at 6:32PM. How long was Jane at Chick-fil-A?

TimeTask Cards
Answer Sheet

1	2	3	4	5
6	7	8	9	10
11	12	13	14	15